Name: _____ Date: _____

1.

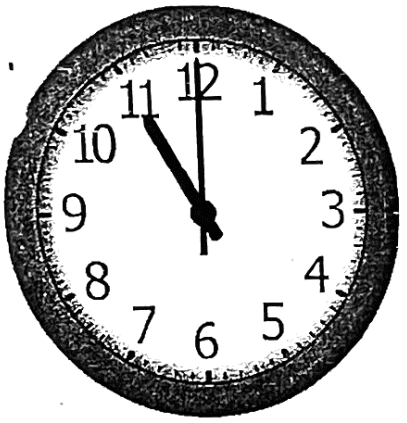

_____ h

2.

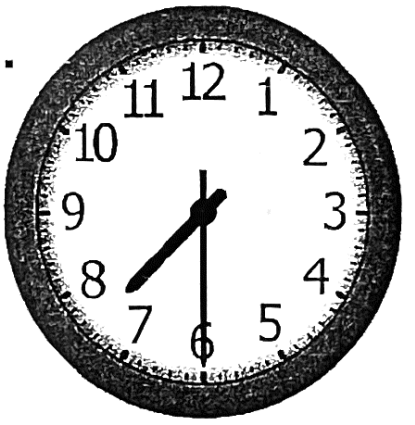

_____ h

3.

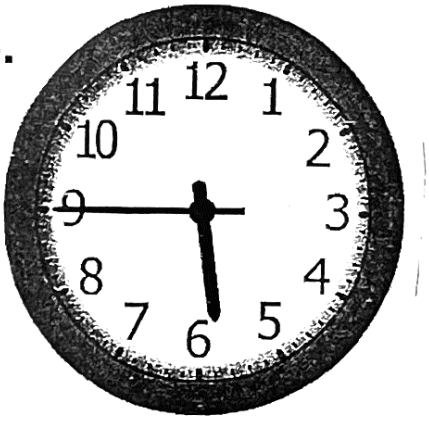

_____ h

4.

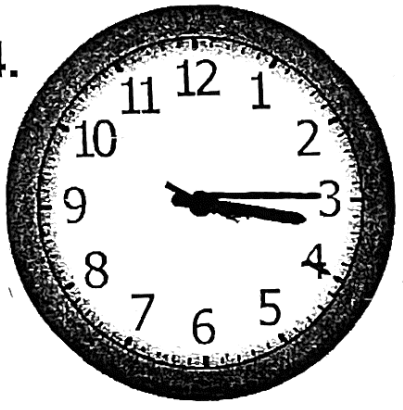

_____ h

5.

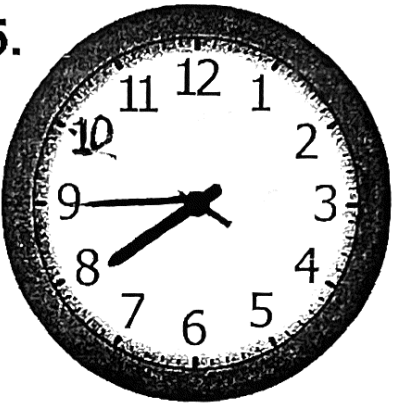

_____ h

6.

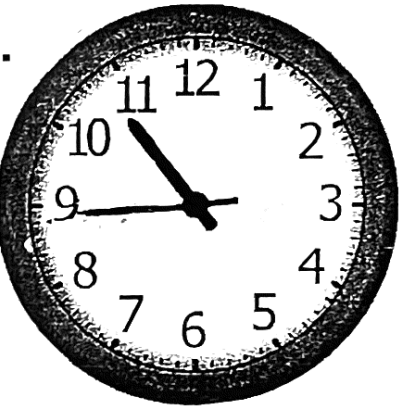

_____ h

7.

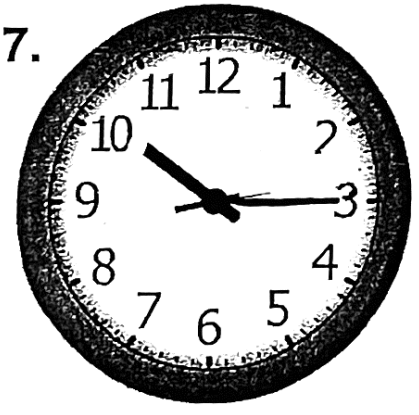

_____ h

8.

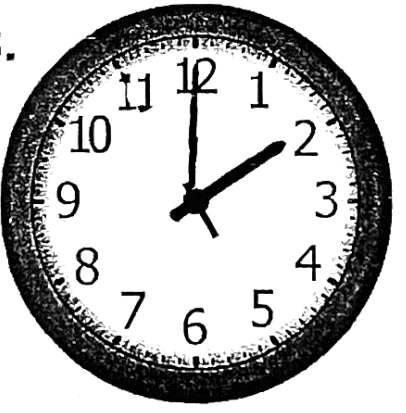

_____ h

9.

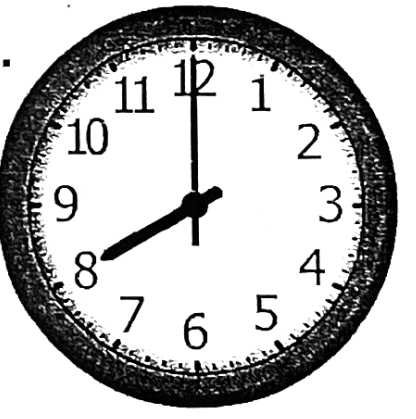

_____ h

Compliments of www.mathnook.com

Name: _____

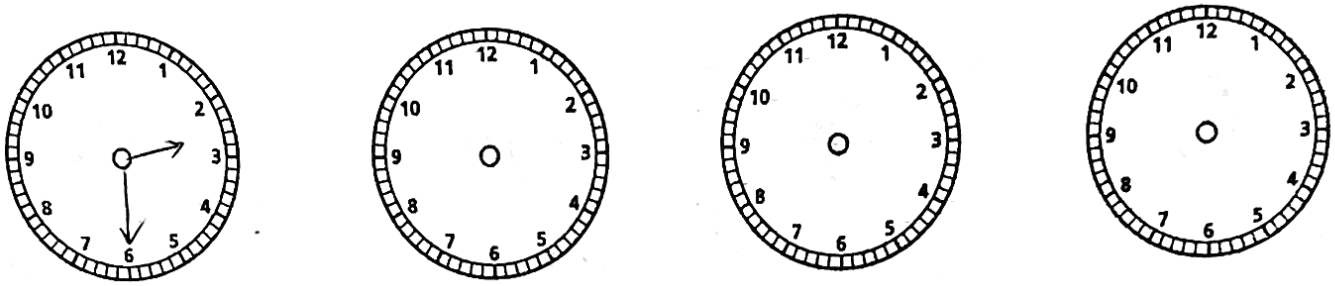

Draw and write the time that is **HALF PAST** the time given. "___ et demie"

2:00 | 11:00 | 5:00 | 9:00

2h30 | _____ | _____ | _____

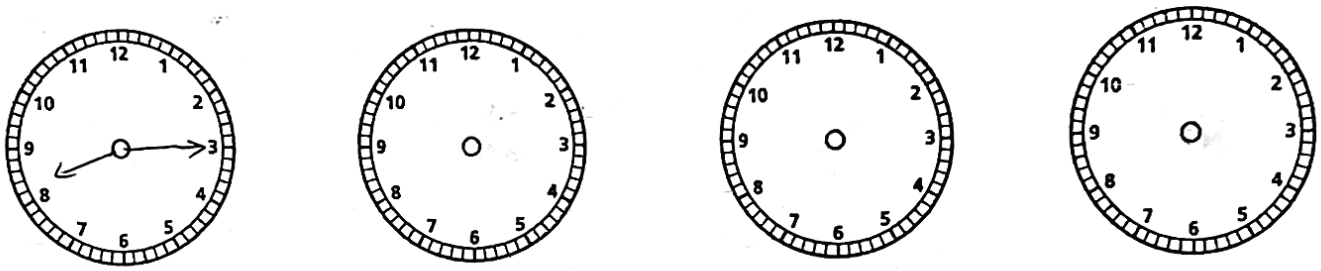

Draw and write the time that is **QUARTER AFTER** the time given. "___ et quart"

8:00 | 1:00 | 10:00 | 4:00

8h15 | _____ | _____ | _____

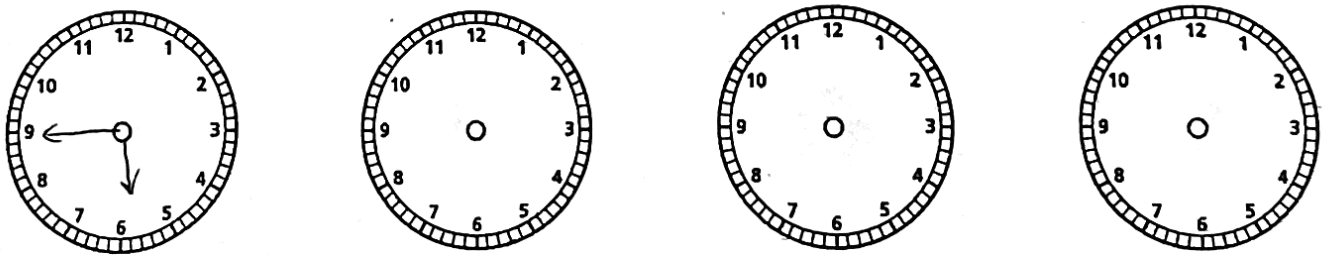

Draw and write the time that is **QUARTER TILL** the time given. "___ moins quart"

6:00 | 12:00 | 3:00 | 7:00

5h45 | _____ | _____ | _____

Write the time.

Half past 4 4h30

Quarter till 2 _____

Quarter after 1 _____

Quarter till 8 _____

Half past 12 _____

Quarter after 5 _____

Half past 3 _____

Quarter till 9 _____